Write down the coordinates for 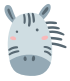 and 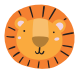 . Use the example given by 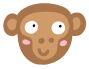 .

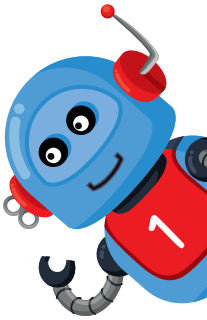

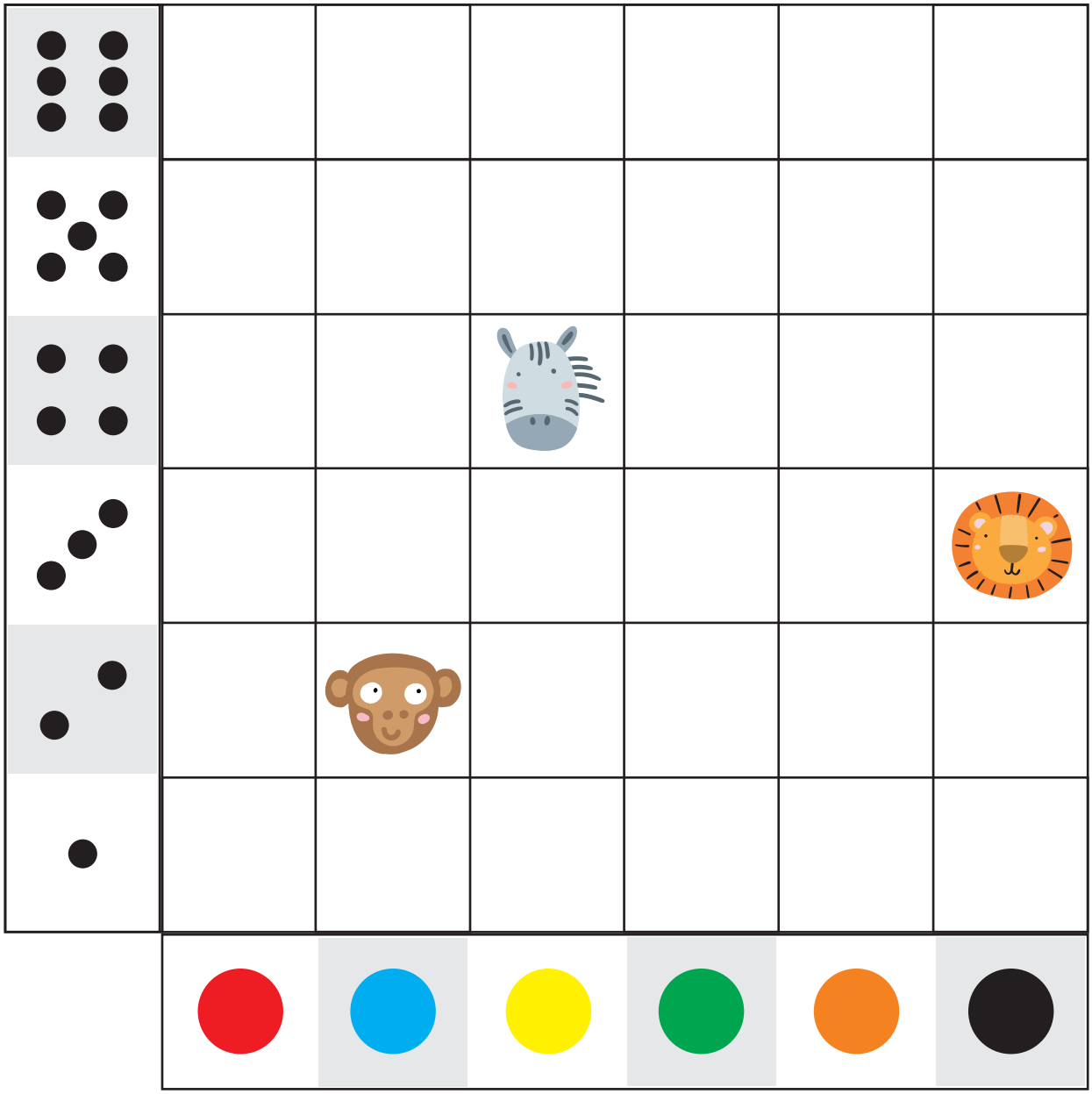

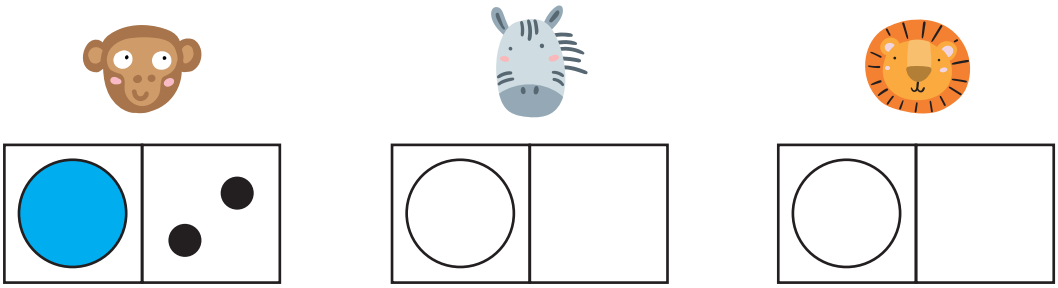